IBPS RRB PO Prelims Memory Based Paper 2020 - Question PDF

Q1. If 2 is subtracted from each even digit and 1 is added to each odd digit in the given number **'2145673'**, then how many digits will appear more than one in the new number thus formed?
(a) None
(b) One
(c) Two
(d) Three
(e) None of these

Directions (2-6): Study the following information carefully and answer the question given below-
Eight persons live in a building of four floors such that ground floor is numbered 1 and floor above it is 2 and so on up to 4th floor. Each of the floor consist of 2 flats as flat-P, which is in west of flat Q. Flat-P of floor-2 is immediately above flat-P of floor-1 and immediately below flat-P of floor-3 and in the same way flat-Q of each floor follow same pattern.
A lives on an even numbered floor. A lives just above the flat of E. B lives to the west of E. One floor gap between D and C. H lives in the east of D. G lives on the 3rd floor. Both F and C live in the different flats.

Q2. Who among the following lives just below the flat in which G lives?
(a) B
(b) C
(c) A
(d) Both (b) and (c)
(e) None of these

Q3. How many floors gap between B and H?
(a) None
(b) Two
(c) One
(d) Either (a) or (c)
(e) Either (b) or (c)

Q4. What is the direction of G with respect to E?
(a) South
(b) North-east
(c) North
(d) East
(e) North-west

Q5. Which of the following floor does C lives?
(a) Floor-1
(b) Floor-4
(c) Floor-3
(d) Floor-2
(e) None of these

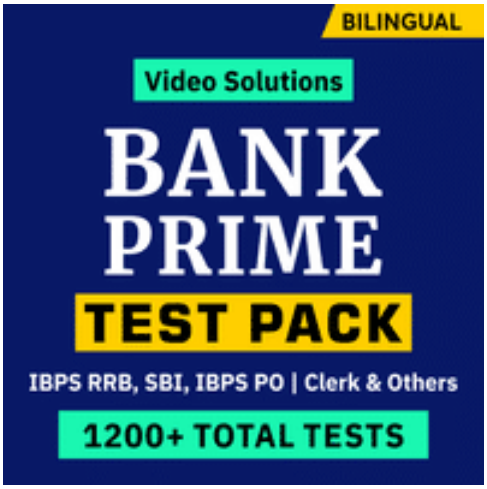

Q6. Which of the following is true regarding H?
(a) Floor 4 – Flat P
(b) Floor3 – Flat Q
(c) Floor 2- Flat P
(d) Floor4- Flat Q
(e) Floor1- Flat Q

Directions (7-11): Study the following information carefully and answer the questions given below:
In a certain code language
'plan to go exam' is coded as 'oj kr mn pc'
'exam today easy' is coded as 'si oj ly'
'plan your exam today' is coded as 'zm oj si mn '
'make your plan today' is coded as 'zm si mn rk'

Q7. What is the code of 'make' as per the given code language?
(a) zm
(b) mn
(c) rk
(d) pc
(e) None of these

Q8. What is the code of 'exam' as per the given code language?
(a) rk
(b) pc
(c) kr
(d) oj
(e) None of these

Q9. What is the code of 'go' as per the given code language?
(a) pc
(b) si
(c) kr
(d) either 'pc' or 'kr'
(e) None of these

Q10. What is the code of 'exam today' as per the given code language?
(a) si oj
(b) mn kr
(c) lv si
(d) zm oj
(e) None of these

Q11. If 'easy to plan' is coded as 'mn ly pc' then what is the code of 'go' as per the given code language?
(a) pc
(b) zm
(c) kr
(d) mn
(e) None of these

Q12. How many pairs of letters are there in the word "**GRANDUAL**" each of which have as many letters between them in the word as they have between them in the English alphabetical series??
(a)Three
(b)Four
(c)Two
(d)One
(e)Five

Directions (13-15): Study the information carefully and answer the questions given below.

Point P is 26m west of point S. Point G is 52m north of point P. Point M is 39m east of point G and point K is 13m south of point G. Point H is 39m north of point S.

Q13. In which direction point P with respect to point M?
(a) South
(b) South-east
(c) North-east
(d) East
(e) None of these

Q14. What is the shortest distance between point K and point H?
(a) 13m
(b) 26m
(c) 39m
(d) 25m
(e) None of these

Q15. If Point Z is 13m north of point H, then what is the distance between point M and point Z?
(a) 13m
(b) 26m
(c) 39m
(d) 25m
(e) None of these

Directions (16-20): Study the following information carefully and answer the question given below-

Seven persons D, G, P, L, J, U and Q are sitting in a row facing to the north. They all have of different ages. D sits 3rd from one of the extreme ends of the row. Q sits 2nd to the right of D. The number of persons sit to the left of Q is same as the number of persons sit to the right of G, who is 20 years old. P sits 4th to the left of the one who is 35 years old. Q is not 35 years old. Total age of immediate neighbours of D is 75 years. J is 30 years old. P is 20 year older than one of his immediate neighbours. U sits to the right of L, who sits immediate to the left of the one who is 25 years old. Q is 5 year younger than P.

Q16. The number of persons sit between L and Q is same as the number of persons sit between P and ___?
(a) D
(b) G
(c) U
(d) Q
(e) None of these

Q17. What is the position of J with respect to Q?
(a) 2nd to the left
(b) Immediate left
(c) Immediate right
(d) 4th to the left
(e) 3rd to the right

Q18. Four of the following five are alike in a certain way and so form a group. Find the one who does not belong to that group?
(a) P
(b) G
(c) J
(d) L
(e) U

Q19. Who among the following is 40 years old?
(a) L
(b) P
(c) D
(d) U
(e) None of these

Q20. Which of the following statement is true?
(a) J sits to the right of L
(b) D sits 3rd to the right of G
(c) P sits at one of the extreme ends
(d) None is true
(e) Q sits immediate right of the one who is 35 years old

Q21. Study the following information carefully and answer the given questions.

Six persons i.e. P, Q, R, S, T and U was born on different days of the same week starting from Monday to Saturday, but not necessarily in the same order. P was born on Friday. Two persons were born between U and P. One person was born between R and S. If T was born immediate before S, then who among the following person was born on Wednesday?
(a) U
(b) R
(c) S
(d) T
(e) None of these

Directions (22-26): Study the following information carefully and answer the question given below-

Ten boxes are placed one above the other. Four boxes are placed between J and M. Two boxes are placed between J and k, which placed above of the J. L is placed just below K. The number of boxes between L and M is same the number of boxes between M and Q. T is placed just above Q. Y is placed just above O. X is adjacent to M. P is placed below X.

Q22. How many boxes are placed between O and L?
(a) One
(b) More than Five
(c) Four
(d) Three
(e) Two

Q23. Four of the following five are alike in a certain way and so form a group. Find the one who does not belong to that group?
(a) T-Y
(b) X-L
(c) K-P
(d) Q-O
(e) M-Q

Q24.

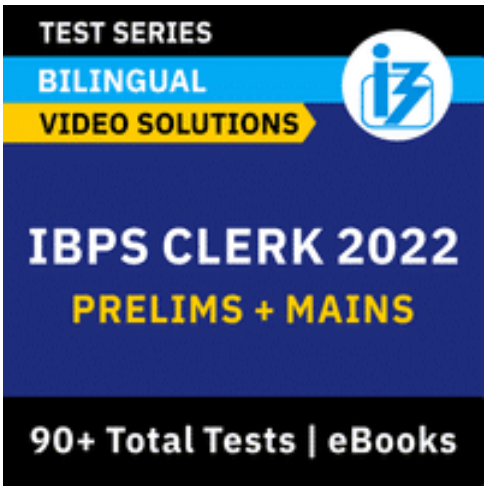

Which of the following statement is true?
(a) L is 3rd from the topmost position
(b) Two boxes placed between K and M
(c) Q is above P
(d) T is placed at bottommost position
(e) Three boxes placed between Y and M

Q25. What is the position of Y from the bottommost?
(a) Seven
(b) Eight
(c) Six
(d) Five
(e) Three

Q26. If T and O interchange their positions then which among the following box is placed just below O?
(a) Y
(b) X
(c) K
(d) Q
(e) None of these

Directions (27-31): Study the following information carefully and answer the question given below-

A certain number of persons sit in a row facing to the north direction. L sits 3rd to the left of M. Five persons sit between M and N. J sits immediate to the right of M. Three persons sit between Q and J. Q does not sit next to N. N is 7th from one of the ends. The number of persons sit to the right of Q is four more than the persons who sit to the left of N. K sits 2nd from one of the ends and sit to the right of M.

Q27. How many persons sit in the above arrangement?
(a) 25
(b) 26
(c) 28
(d) 24
(e) None of these

Q28. If two persons sit between X and N, then what is the position of X with respect to L?
(a)4th to the left
(b) 6th to the left
(c) 5th to the right
(d) 3rd to the left
(e) 7th to the left

Q29. How many persons sit between L and J?
(a) Five
(b) None of these
(c) Seven
(d) Four
(e) Three

Q30. What is the position of L with respect to Q?
(a) 8th to the right
(b) 8th to the left
(c) 6th to the right
(d) 5th to the left
(e) None of these

Q31. How many persons sit to the right of the one, who sits immediate left of J?
(a) Ten
(b) Seven
(c) None of these
(d) Eight
(e) Eleven

Directions (32-35): In these questions, relationships between different elements are shown in the statements. These statements are followed by two conclusions. Give answer

Q32.
Statements:
$Z > O = G < I \leq S > P$
Conclusions:
I. $S > O$
II. $P > G$
(a) If only conclusion I follows.
(b) If only conclusion II follows.
(c) If either conclusion I or II follows
(d) If neither conclusion I nor II follows.
(e) If both conclusions I and II follow.

Q33.
Statements:
$K \geq M > W \geq T \leq Y < Q$
Conclusions:
I. $T < Q$
II. $T < K$
(a) If only conclusion I follows.
(b) If only conclusion II follows.
(c) If either conclusion I or II follows
(d) If neither conclusion I nor II follows.
(e) If both conclusions I and II follow.

Q34.

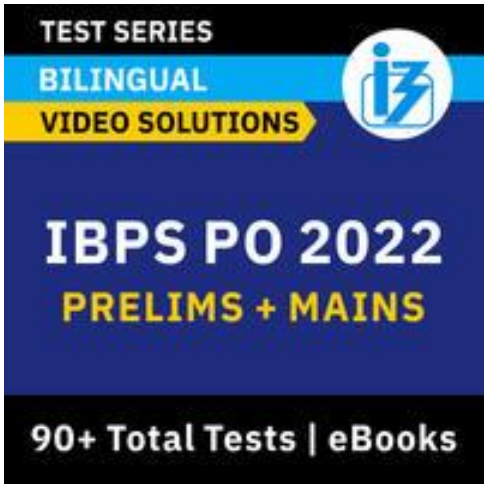

Statement:

$J \leq V < R > M, L > M = I \geq H$

Conclusions:

I. $V \geq H$

II. $H \leq M$

(a) If only conclusion I follows.
(b) If only conclusion II follows.
(c) If either conclusion I or II follows
(d) If neither conclusion I nor II follows.
(e) If both conclusions I and II follow.

Q35.

Statement:

$I = H \geq B \geq N < D > L$

Conclusions:

I. $B < N$

II. $L > H$

(a) If only conclusion I follows.
(b) If only conclusion II follows.
(c) If either conclusion I or II follows
(d) If neither conclusion I nor II follows.
(e) If both conclusions I and II follow.

Directions (36-40): Study the following information carefully and answer the question given below-

Nine persons sit around a circular table. Some of them are facing to the centre while some are facing outside the centre. C sits 2nd to the right of A, who faces inside. Two persons sit between C and G. J sits 3rd to the left of G. L sits 2nd to the left of J, who does not sit next to C. B sits 3rd to the right of L and is an immediate neighbour of P. K sits 4th to the right of H, who does not sit near J. Both B and P face same direction as A. C and G face opposite direction to each other. K does not face outside.

Q36. What is the position of P with respect to K?
(a) 3rd to the right
(b) 2nd to the left
(c) Immediate left
(d) 3rd to the left
(e) 5th to the right

Q37. How many persons sit between J and H, when counted from the left of H?
(a) Five
(b) Six
(c) Four
(d) One
(e) Three

Q38. Four of the following five are alike in a certain way and so form a group. Find the one who does not belong to that group?
(a) C-H
(b) L-K
(c) B-J
(d) H-L
(e) B-P

Q39. How many persons sit between G and H, when counted from the left of G?
(a) Three
(b) Five
(c) Two
(d) Four
(e) None of these

Q40. How many persons face outside from the centre?
(a) Three
(b) Four
(c) None of these
(d) Six
(e) Five

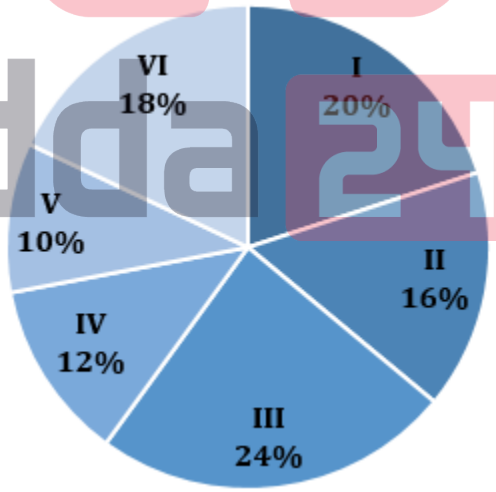

Directions (41-46): Pie chart shows the percentage distribution of total students appeared in six different shifts of an exam. Study the pie chart given below and answer the following questions.

Total students appeared in exam - 5500

Q41. Find average number of students appeared in shift I, II & IV of the exam.
(a) 1040
(b) 900
(c) 720
(d) 1140
(e) 880

Q42. Find the central angle for students appeared in shift II of the examination.
(a) 64.2°
(b) 48°
(c) 57.6°
(d) 43.6°
(e) 52.8°

Q43. Find total number of students appeared in shift V & VI together of the examination.
(a) 1740
(b) 1600
(c) 1820
(d) 1960
(e) 1540

Q44. Students appeared in shift III & IV together of the examination are what percent more or less than students appeared in shift I of the examination?
(a) 90%
(b) 80%
(c) 70%
(d) 50%
(e) 60%

Q45. Find ratio of students appeared in shift IV & VI together of the examination to students appeared in shift II & III together of the examination.
(a) 3:4
(b) 5:7
(c) 4:3
(d) 7:5
(e) None of the above.

Q46. Students appeared in shift I & VI together of the examination are how much more or less than students appeared in shift III & V together of the examination?
(a) 330
(b) 150
(c) 360
(d) 280
(e) 220

Q47. A vessel contains mixture of milk and water in the ratio of 7:1 respectively. 24 liters mixture is removed from the vessel and if the quantity of remaining milk in the vessel is 56 liters, then find quantity of water in the vessel initially.
(a) 11 liters
(b) 15 liters
(c) 12 liters
(d) 9 liters
(e) 8 liters

Q48. A & B together can complete a piece of work in 9 days. Time taken by A alone to complete the same work is 7.5 days less than time taken by B alone to complete the same work. In how many days B alone will complete 2/9 of the work?
(a) 8 days
(b) 6 days
(c) 7 days
(d) 5 days
(e) 4 days

Q49. Ratio of ages of A and B, 4 years later is 8:9 respectively. If average of present ages of A & B is 47 years, then find difference in present ages of A & B.
(a) 5 years
(b) 6 years
(c) 3 years
(d) 2 years
(e) 4 years

Q50. There are 75% boys out of total students (boys + girls) in a school and 39% of the total students of the school went on a picnic. If 32% of the total boys went on a picnic, then find what percent of total girls went on a picnic?
(a) 60%
(b) 90%
(c) 75%
(d) 80%
(e) 50%

Q51. Number of passed students in an exam in section A & B are 240 & 210 respectively. If in section A 40% of the total students got failed and in section B 30% of the total students got failed, then find difference between total number of students in section A & B.
(a) 40
(b) 80
(c) 150
(d) 120
(e) 100

Directions (52-56): In the given questions, two equations (I) & (II) are given. You have to solve both the equations and mark the answer accordingly.

Q52.

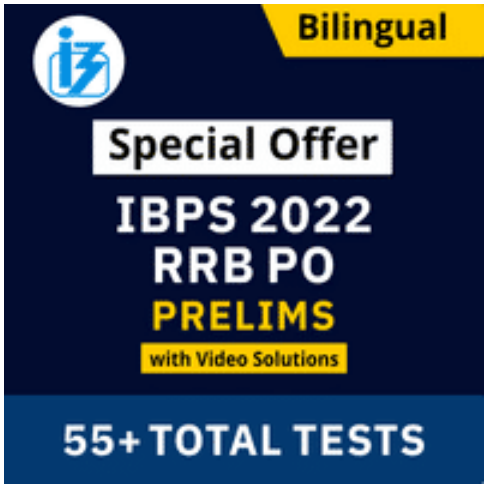

I. $x^2 + 9x + 20 = 0$
II. $8y^2 - 15y + 7 = 0$
(a) x<y
(b) x>y
(c) x≤y
(d) x≥y
(e) x=y or no relation.

Q53.

I. $x^2 - 11x + 30 = 0$

II. $y^2 + 12y + 36 = 0$

(a) x<y
(b) x>y
(c) x≤y
(d) x≥y
(e) x=y or no relation.

Q54.

I. $x^2 + 13x + 40 = 0$

II. $y^2 + 7y + 10 = 0$

(a) x<y
(b) x>y
(c) x≤y
(d) x≥y
(e) x=y or no relation.

Q55.

I. $x^2 - 20x + 91 = 0$

II. $y^2 + 16y + 63 = 0$

(a) x<y
(b) x>y
(c) x≤y
(d) x≥y
(e) x=y or no relation.

Q56.

I. $x^2 - x - 12 = 0$

II. $y^2 + 5y + 6 = 0$

(a) x<y
(b) x>y
(c) x≤y
(d) x≥y
(e) x=y or no relation.

Directions (57-62): Study the table given below and answer the following questions.

Table gives information about total number of students in 3 different schools in 1999 & 2000 and also gives information about total number of girls in these 3 schools in 1999 & 2000.

School	Year			
	1999		2000	
	Total students	Total Girls	Total students	Total girls
A	720	360	900	450
B	360	180	600	180
C	450	270	400	120

Note: Total students in any school in any year = Total (Boys + Girls) in that school in that year.

Q57. If average number of students in school A in 1999, 2000 & 2001 are 700, then find total number of students in school A in 2001.
(a) 540
(b) 480
(c) 420
(d) 600
(e) 360

Q58. Number of girls in school – A & B together in 2000 are what percent more or less than total number of students in school – B & C together in 2000?
(a) 27%
(b) 42%
(c) 37%
(d) 30%
(e) 45%

Q59. Find total number of boys in school – A, B & C together in 1999.
(a) 720
(b) 640
(c) 680
(d) 760
(e) 800

Q60. Average number of students in school – A, B & C in 1999 are what percent of total students in school – B in 2000?
(a) 95%
(b) 85%
(c) 75%
(d) 55%
(e) 65%

Q61. Find ratio of number of boys in school – B in 2000 to number of boys in school – C in 2000.
(a) 5:4
(b) 4:5
(c) 2:3
(d) 3:2
(e) None of the above.

Q62. Total number of girls in school – A, B & C together in 1999 are how much more or less than total number of girls in school – A, B & C together in 2000?
(a) 140
(b) 60
(c) 180
(d) 90
(e) 100

Directions (63-67): In the following questions, calculate quantity I and quantity II, compare them and answer according to the following options.

Q63. Quantity I: Profit earned on selling an article at Rs. 450 at 20% profit
Quantity II: Cost price of the article which is sold at Rs.84 on 20% profit
(a) If Quantity I > Quantity II
(b) If Quantity I < Quantity II
(c) If Quantity I ≥ Quantity II
(d) if Quantity I ≤ Quantity II
(e) if Quantity I = Quantity II or no relation can be established

Q64. In a village there are 60% males and rest are females. 30% of total male are illiterate and 25% of total female are illiterate. Number of illiterate males is 1152.
Quantity I: Literate females in the village.
Quantity II: 1940
(a) If Quantity I > Quantity II
(b) If Quantity I < Quantity II
(c) If Quantity I ≥ Quantity II
(d) if Quantity I ≤ Quantity II
(e) if Quantity I = Quantity II or no relation can be established

Q65. A man invested Rs. P at 12% p.a. on simple interest for two years.
Quantity I: If at the end of second year he gets Rs.1200 as interest, then find Rs.P.
Quantity II: Rs.6000
(a) If Quantity I > Quantity II
(b) If Quantity I < Quantity II
(c) If Quantity I ≥ Quantity II
(d) if Quantity I ≤ Quantity II
(e) if Quantity I = Quantity II or no relation can be established

Q66. Ploughing cost of a rectangular field is Rs.288 at the rate of Rs.3 per square meter. Length of the field is 4 meters more than the width of field.
Quantity I: Length of rectangular field.
Quantity II: 12 meters.
(a) If Quantity I > Quantity II
(b) If Quantity I < Quantity II
(c) If Quantity I ≥ Quantity II
(d) if Quantity I ≤ Quantity II
(e) if Quantity I = Quantity II or no relation can be established

Q67. Quantity I: Sum of present ages of Shivam and Prashant is 32 years and Shivam is 8 years older than Prashant. Find present age of Prashant.
Quantity II: 15 years.
(a) If Quantity I > Quantity II
(b) If Quantity I < Quantity II
(c) If Quantity I ≥ Quantity II
(d) if Quantity I ≤ Quantity II
(e) if Quantity I = Quantity II or no relation can be established

Q68. 'A' invested Rs.4000 and 'B' invested Rs.1000 more than A. After eight months 'C' invested Rs.3000. If at the end of the year 'C' gets profit of Rs.700, then find the total profit.
(a) Rs.7000
(b) Rs.8400
(c) Rs.5600
(d) Rs.8800
(e) Rs.6400

Q69. 440 meters long train passes a platform in 80 seconds. If speed of train is increased by 3 m/sec, then it crosses a pole in 22 seconds. Find the length of platform.
(a) 720m
(b) 840m
(c) 700m
(d) 920m
(e) 900m

Q70. Selling price of an article becomes Rs.2160 after giving two successive discounts of x% and 25% and marked price of article is Rs.3600. Find the cost price of article if there is a profit of x% on selling the article after giving two successive discounts.
(a) Rs. 1720
(b) Rs.1500
(c) Rs.1600
(d) Rs.1800
(e) Rs.1900

Q71. Three are 5 green balls, 7 blue balls and 3 red balls in a bag. If 2 balls are chosen randomly from the bag, then find the probability that at least one ball is green ball.
(a) 1/9
(b) 2/7
(c) 3/8
(d) 3/5
(e) 4/7

Q72. Speed of boat in still water is six times of speed of stream. If boat covers 210 km in upstream in 7 hours, then find the downstream speed of boat?
(a) 42 km/hr.
(b) 36 km/hr.
(c) 30 km/hr.
(d) 32 km/hr.
(e) 24 km/hr.

Q73. Length of rectangle 'A' is 125% of its breadth and area of rectangle 'A' is 1280 cm^2. If width of rectangle 'A' is half of the side of a square, then find perimeter of square.
(a) 72m
(b) 64m
(c) 84m
(d) 96m
(e) 60m

Q74. The average weight of a class of 45 girls is 53 kg. It was later found that weight of two girls was read as 49 kg and 57 kg instead of 45 kg and 52 kg. Find the actual average weight of the class.
(a) 54 kg
(b) 53.40 kg
(c) 50.6 kg
(d) 52.80 kg
(e) 51.5 kg

Directions (75-80): Find the value of (?) in the following number series.

Q75. 1.5, 3, 12, 72, 576, ?
(a) 5480
(b) 5620
(c) 5580
(d) 5340
(e) 5760

Q76. 80, 66, 85, 61, 90, ?
(a) 50
(b) 56
(c) 64
(d) 60
(e) 63

Q77. 163, ?, 43, 23, 13, 8
(a) 92
(b) 83
(c) 78
(d) 54
(e) 69

Q78. 150, 152, 157, 167, 184, ?
(a) 229
(b) 245
(c) 232
(d) 210
(e) 206

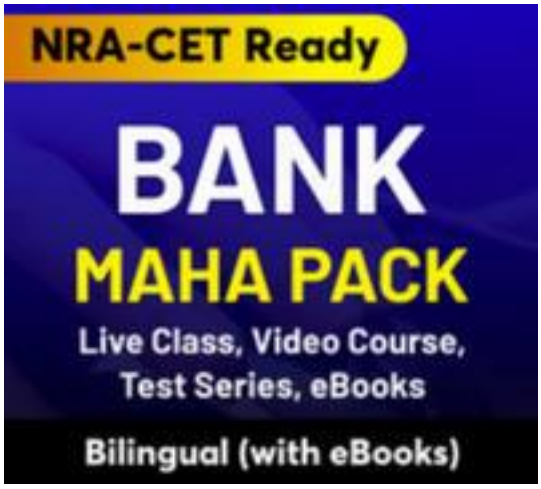

Q79. 3.5, 2.5, 3, 6, 20, ?
(a) 95
(b) 80
(c) 65
(d) 75
(e) 90

Q80. 6300, ?, 525, 105, 17.5, 2.5
(a) 2400
(b) 2100
(c) 4200
(d) 5200
(e) 3600

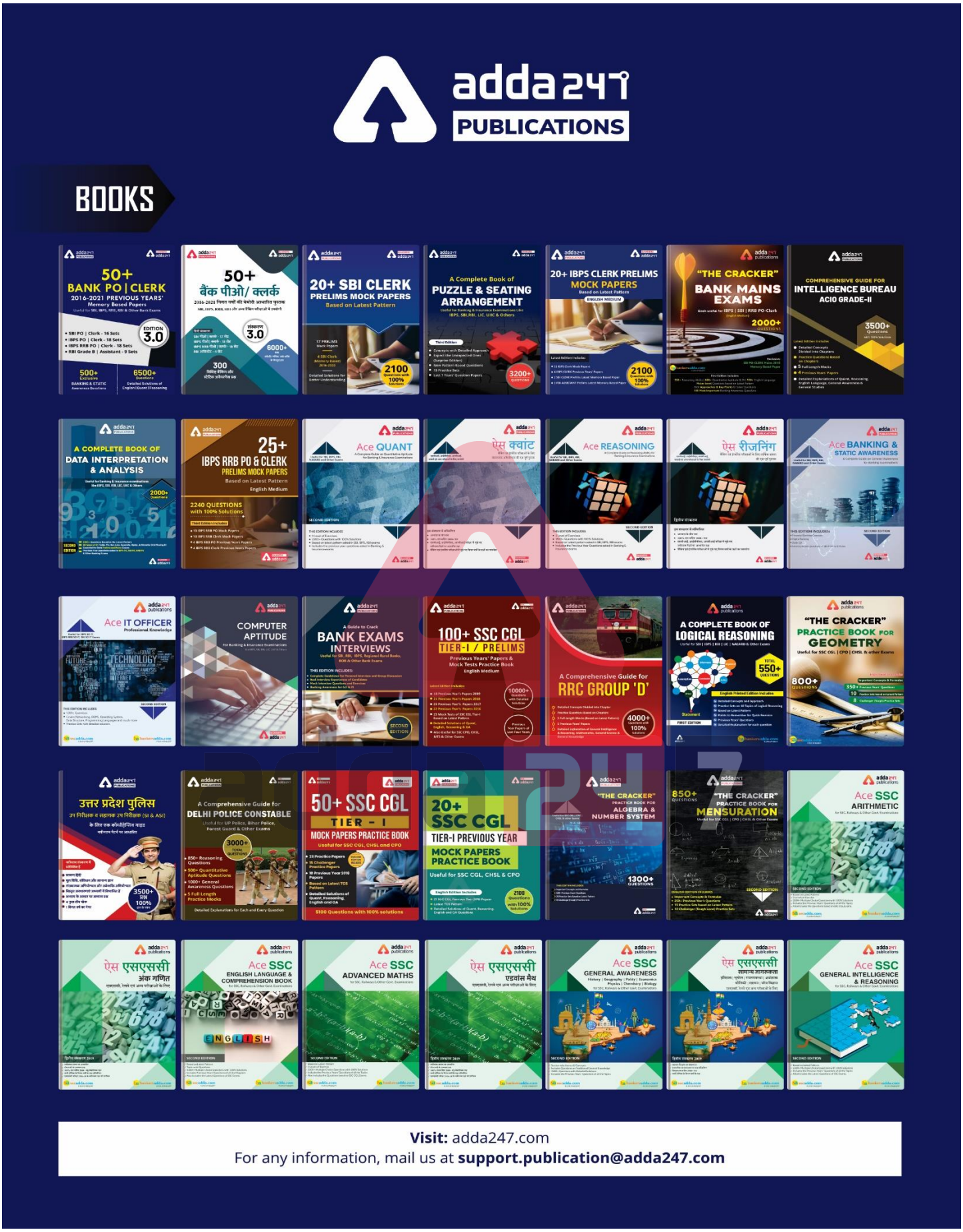
adda247 PUBLICATIONS
BOOKS
50+ BANK PO | CLERK
50+ बैंक पीओ/ क्लर्क
20+ SBI CLERK PRELIMS MOCK PAPERS
A Complete Book of PUZZLE & SEATING ARRANGEMENT
20+ IBPS CLERK PRELIMS MOCK PAPERS
"THE CRACKER" BANK MAINS EXAMS
COMPREHENSIVE GUIDE FOR INTELLIGENCE BUREAU ACIO GRADE-II
A COMPLETE BOOK OF DATA INTERPRETATION & ANALYSIS
25+ IBPS RRB PO & CLERK PRELIMS MOCK PAPERS
Ace QUANT
ऐस क्वांट
Ace REASONING
ऐस रीजनिंग
Ace BANKING & STATIC AWARENESS
Ace IT OFFICER
COMPUTER APTITUDE
BANK EXAMS INTERVIEWS
100+ SSC CGL TIER-I / PRELIMS
A Comprehensive Guide for RRC GROUP 'D'
A COMPLETE BOOK OF LOGICAL REASONING
"THE CRACKER" PRACTICE BOOK FOR GEOMETRY
उत्तर प्रदेश पुलिस
A Comprehensive Guide for DELHI POLICE CONSTABLE
50+ SSC CGL TIER - I MOCK PAPERS PRACTICE BOOK
20+ SSC CGL TIER-I PREVIOUS YEAR MOCK PAPERS PRACTICE BOOK
"THE CRACKER" PRACTICE BOOK FOR ALGEBRA & NUMBER SYSTEM
"THE CRACKER" PRACTICE BOOK FOR MENSURATION
Ace SSC ARITHMETIC
ऐस एसएससी अंक गणित
Ace SSC ENGLISH LANGUAGE & COMPREHENSION BOOK
Ace SSC ADVANCED MATHS
ऐस एसएससी एडवांस मैथ
Ace SSC GENERAL AWARENESS
ऐस एसएससी सामान्य जागरूकता
Ace SSC GENERAL INTELLIGENCE & REASONING
Visit: adda247.com
For any information, mail us at support.publication@adda247.com