All rights reserved. No part of this publication may be reproduced, distributed, or transmitted in any form or by any means, electronic, mechanical, photocopying, recording or otherwise, or stored in any retrieval system of any nature without the permission of cracku.in, application for which shall be made to support@cracku.in

Downloaded from cracku.in

# SSC MTS 27th October 2021 Shift-3

## English Language

1. **Select the most appropriate ANTONYM of the given word.**
   **ABSORB**

**A** Eject

**B** Oppose

**C** Solve

**D** Drink

**Answer:** A

2. **Select the most appropriate ANTONYM of the given word.**
   **ADD**

**A** Increase

**B** Continue

**C** Remove

**D** Multiply

**Answer:** C

3. **Select the most appropriate words to fill in the blank.**
   **Mr. Patel is the manager, so you need to explain _____.**

**A** to him

**B** to her

**C** from her

**D** for him

**Answer:** A

4. **Select the most appropriate word to fill in the blank. _____, not revenge, is the key to happiness and peace.**

**A** Forgiveness

**B** Arrogance

**C** Pride

**D** Humility

**Answer:** A

SSC MTS Previous Papers (DOWNLOAD PDF)

Downloaded from cracku.in

5. **The given sentence contains a grammatical error. Identify the segment that contains the error.**
**My cousin is not like going for a walk very much.**

**A** very much

**B** is not like

**C** My cousin

**D** going for a walk

**Answer:** B

6. **Choose the correctly spelt word.**

**A** Gramar

**B** Gramer

**C** Grammar

**D** Grrammer

**Answer:** C

7. **The given sentence contains a grammatical error. Identify the segment that contains the error.**
**Last Saturday evening we go to a party.**

**A** Last Saturday

**B** a party

**C** evening we

**D** go to

**Answer:** D

SSC CHSL Prevoius Papers (DOWNLOAD PDF)

8. **Select the most appropriate synonym of the given word.**
**ACTIVE**

**A** Quiet

**B** Busy

**C** Lazy

**D** Similar

**Answer:** B

9. **Select the most appropriate word to fill in the blank.**
**Two people were _____ to death when a bike hit a truck.**

**A** crushed

**B** fell

Downloaded from cracku.in

**C** brushed

**D** rushed

**Answer:** A

10. **Select the most appropriate word that means the same as the group of words given. A change in the form or nature of something**

**A** Metamorphosis

**B** Hibernation

**C** Camouflaging

**D** Refraction

**Answer:** A

## SSC Stenographer Previous Papers (Download PDF)

11. **Select the most appropriate option to substitute the underlined segment in the given sentence.**
**I cannot <u>put with</u> his rudeness any longer.**

**A** put up with

**B** put up

**C** put away

**D** put up to

**Answer:** A

12. **Choose the correctly spelt word.**

**A** Fulcrum

**B** Falkrum

**C** Phelcram

**D** Phalkram

**Answer:** A

13. **The given sentence contains a grammatical error. Identify the segment that contains the error.**
**They could be pass their exams if they studied harder.**

**A** if they

**B** studied harder

**C** They could be

**D** pass their exams

**Answer:** C

Downloaded from cracku.in

14. **Select the most appropriate option to substitute the underlined segment in the given sentence.**
**Juliet is telling to Ben to complete the work immediately.**

**A** telling

**B** informing to

**C** saying

**D** asking to

**Answer:** A

15. **Select the most appropriate meaning of the given idiom.**
**Back up**

**A** Stand up to fight

**B** Think about the past

**C** Defend or support

**D** Withdraw

**Answer:** C

16. **Select the most appropriate words to fill in the blank.**
**The job offer was too good for Ranjith to _____.**

**A** turn from

**B** turn back

**C** turn off

**D** turn down

**Answer:** D

SSC CGL Previous Papers (DOWNLOAD PDF)

17. **Select the most appropriate word that means the same as the group of words given.**
**Hard and difficult to bend**

**A** Flexible

**B** Strong

**C** Pliable

**D** Rigid

**Answer:** D

Downloaded from cracku.in

18. **Select the most appropriate option to substitute the underlined segment in the given sentence. If there is no need to substitute it, select 'No substitution required'.**

**She came to work in spite of the heavy rain.**

**A** while

**B** despite of

**C** although

**D** No substitution required

**Answer:** D

19. **Select the most appropriate meaning of the given idiom.**
**Work out**

**A** Struggle very hard

**B** Exercise or develop a plan

**C** Do something successfully

**D** Work very hard

**Answer:** B

## SSC CGL Free Mock Test (Latest Pattern)

20. **Select the most appropriate synonym of the given word.**
**BIND**

**A** Bend

**B** Spoil

**C** Fasten

**D** Tighten

**Answer:** C

**Instructions [21 - 25 ]**

In the following passage, some words have been deleted. Fill in the blanks with the help of the options given. Select the most appropriate option for each blank.

Recently, there was a news report about a man who tried to catch a robber but suffered a hip (1)_____ in the process. The victim was a plumber and he was (2)_____ in the hall outside the bedroom. He had left the bedroom door open for better ventilation. (3)_____ two hours after midnight, he heard some noise from the bedroom. When he went in to check, he found a man (4)_____ open the cupboard and taking away jewellery and cash. On seeing him, the robber tried to escape and jumped from the second floor. The plumber (5)_____ the robber and jumped after him. Unfortunately, he hit a concrete wall and broke his hip; he was rushed to a nearby hospital. The robber managed to escape.

21. **Select the most appropriate option to fill in blank no. 1.**

**A** fracture

**B** disease

Downloaded from cracku.in

**C** condition

**D** problem

**Answer:** A

22. **Select the most appropriate option to fill in blank no. 2.**

**A** being sleeping

**B** been sleeping

**C** had been sleeping

**D** sleeping

**Answer:** D

## SSC CHSL Free Mock Test (Latest Pattern)

23. **Select the most appropriate option to fill in blank no. 3.**

**A** For

**B** About

**C** By

**D** At

**Answer:** B

24. **Select the most appropriate option to fill in blank no. 4.**

**A** opening

**B** breaking

**C** closing

**D** examining

**Answer:** B

25. **Select the most appropriate option to fill in blank no. 5.**

**A** chased

**B** ran

**C** darted

**D** dashed

**Answer:** A

## SSC Stenographer Previous Papers (Latest Pattern)

Downloaded from cracku.in

26. **Select the correct mirror image of the given figure when the mirror is placed to the right side of the figure. image**

**A** image1

**B** image2

**C** image3

**D** image4

**Answer:** C

## SSC GD Constable Free Mock Test (Latest Pattern)

27. **In a certain code language, ROMAN is written as ILNZM. How will FRANCE be written in the same code language?**

**A** UIZMVX

**B** XIZMVU

**C** UIZMXV

**D** VIZMUX

**Answer:** C

28. **Which two signs should be interchanged to make the given equation correct?**
$45 \times 10 - 125 \div 25 + 5 = 30$

**A** $\div$ and $-$

**B** $\times$ and $+$

**C** $\times$ and $-$

**D** $-$ and $+$

**Answer:** B

29. **In a certain code language, TRY is coded as 21 and SAGE is coded as 8. How will COURAGE be coded in the same language?**

**A** 17

**B** 10

**C** 7

**D** 70

**Answer:** B

## SSC MTS Free Mock Test (Latest Pattern)

30. **Select the option that is related to the third letter-cluster in the same way as the second letter-cluster is related to the first letter-cluster.**
**FOCUS : OQLWB : : MINOR :?**

Downloaded from cracku.in

**A** VKWPB

**B** WKVQB

**C** VKWQA

**D** VJVQA

**Answer:** C

31. **Select the option that indicates the correct arrangement of the following words as they would appear in the English dictionary.**
    **1. Calibrate**
    **2. California**
    **3. Caliphate**
    **4. Calicut**
    **5. Caliber**
    **6. Caliper**

**A** 4, 1, 5, 6, 3, 2

**B** 5, 1, 4, 2, 6, 3

**C** 1, 5, 4, 2, 6, 3

**D** 5, 1, 2, 4, 3, 6

**Answer:** B

32. **Four letter-clusters have been given, out of which three are alike in some manner and one is different. Select the odd letter-cluster.**

**A** EFK

**B** CDI

**C** GHN

**D** ABG

**Answer:** C

## SSC CPO Free Mock Test (Latest Pattern)

33. **Given below is a pattern out of which a section has been cut. Select the option which, when placed correctly, will complete the pattern. image**

**A** image1

**B** image2

**C** image3

**D** image4

**Answer:** A

Downloaded from cracku.in

34. **Two statements are given, followed by two conclusions numbered I and II. Assuming that the information given in the statements is true, even if it appears to be different than commonly known facts, decide which of the conclusions logically follow(s) from the statements.**

**Statements:**
**1. Some trees are branches.**
**2. All woods are branches.**

**Conclusions:**
**I. All trees are woods.**
**II. All branches are woods.**

**A** Both conclusions I and II follow

**B** Only conclusion I follows

**C** Only conclusion II follows

**D** Neither conclusion I nor II follows

**Answer:** D

35. **In a certain code language, ZEAL is coded as B21N and PLACE is coded as RN1E2. How will MORNING be coded in the same language?**

**A** O4TQ3QI

**B** O4TP3PI

**C** P5UQ9QJ

**D** 44TP3P3

**Answer:** B

SSC MTS Free Preparation App

36. **A paper is folded and cut as shown below. How will it appear when unfolded? image**

**A** image1

**B** image2

**C** image3

**D** image4

**Answer:** C

37. **Select the figure that will come next in the following figure series. image**

**A** image1

**B** image2

**C** image3

**D** image4

**Answer:** D

Downloaded from cracku.in

38. **In a certain code language, MOLE is written as ELOM. How will DRIVE be written in the same code language?**

**A** ERIVD

**B** EVIRD

**C** ERIDV

**D** EVIDR

**Answer:** B

285 SSC Mocks - Just RS. 249

39. **Four statements are given, followed by three conclusions numbered I, II and III. Assuming that the information given in the statements is true, even if it appears to be different than commonly known facts, decide which of the conclusions logically follow(s) from the statements.**
**Statements:**
**1. All dusts are natures.**
**2. No natures are rivers.**
**3. All waters are rivers.**
**4. Some liquids are waters.**

**Conclusions:**
**I. Some natures are waters.**
**II. All natures are dusts.**
**III. All rivers are liquids.**

**A** Both conclusions I and II follow

**B** All conclusions I, II and III follow

**C** None of the conclusions follow

**D** Only conclusion III follows

**Answer:** C

40. **'Chapter' is related to 'Book' in the same way as 'Compartment' is related to '_____'.**

**A** Rail

**B** Engine

**C** Wheel

**D** Train

**Answer:** D

41. **Seven friends Aditya, Harsha, Sravya, Nidhi, Karun, Prem and Umesh, are sitting in a row facing north, but not necessarily in the same order, and watching a film in the theatre. Prem sits at the second position from either right or left. Two persons sit between Nidhi and Prem. Sravya sits fourth to the left of Karun. Umesh sits to the immediate left of Nidhi. Harsha sits third to the right of Sravya. Sravya is not sitting at an extreme end.**

**Who sits to the immediate right of Prem?**

**A** Aditya

**B** Karun

Downloaded from cracku.in

**C** Nidhi

**D** Sravya

**Answer:** D

SSC Exam Free Videos (Youtube)

42. **Study the following pattern carefully and select the option that represents the value of X.**
**1 3 5 7 11**
**2 11 28 X 126**

**A** 41

**B** 35

**C** 49

**D** 53

**Answer:** D

43. **Select the option that is related to the third number in the same way as the second number is related to the first number.**
**13 : 182 : : 18 : ?**

**A** 338

**B** 306

**C** 324

**D** 342

**Answer:** D

44. **Select the number that can replace the question mark (?) in the following series.**
**?, 7, 14, 42, 168**

**A** 4

**B** 3

**C** 1

**D** 7

**Answer:** D

SSC Study Material

45. **Seven employees of a company—Chandan, Ayyappan, Sukesh, Rekha, Ankit, Madhavi, Sadhvi—are seated around a circular conference table facing the centre.**

**1. Chandan is between Ayyappan and Sukesh.**
**2. Rekha, who is second to right of Sukesh, is between Ankit and Madhavi.**
**3. Ankit is not the neighbour of Sadhvi.**
**Which of the following statements is WRONG?**

**A** Ankit is to the immediate left of Rekha.

Downloaded from cracku.in

**B** Madhavi is third to the right of Sukesh.

**C** Rekha is to the immediate right of Madhavi.

**D** Sadhvi is third to the right of Ankit.

**Answer:** C

46. **Select the option in which the given figure is embedded (rotation is NOT allowed). image**

**A** image1

**B** image2

**C** image3

**D** image4

**Answer:** B

47. **In the given figure, the circle represents kids, the triangle represents girls and the rectangle represents human beings. Which portion represents human beings who are girls but NOT kids? image**

**A** B

**B** E

**C** C

**D** D

**Answer:** B

## SSC Daily Practice Set

48. **Select the correct sequence of mathematical signs to sequentially replace the * signs and balance the given equation.**
**16 * 280 * 6 * 84 * 4 = 0**

**A** $-, \times, +, \div$

**B** $\times, -, \div, +$

**C** $\div, +, -, \times$

**D** $-, \times, \div, +$

**Answer:** D

49. **Study the given pattern carefully and select the number that can replace the question mark (?) in it.**
**3 4 343**
**6 8 2744**
**9 ? 1331**

**A** 12

**B** 8

**C** 2

Downloaded from cracku.in

**D** 11

**Answer:** C

50. **Select the option that is related to the third term in the same way as the second term is related to the first term.**
**Mirror : Reflection : : Prism : ?**

**A** Reflection

**B** Scattering

**C** Inversion

**D** Dispersion

**Answer:** D

## SSC GK Free Tests

## Numerical Aptitude

51. **Three numbers are coprime to each other such that the product of the first two numbers is 88 and that of the last two numbers is 165.The sum of all three numbers is:**

**A** 44

**B** 38

**C** 36

**D** 34

**Answer:** D

## SSC GK Questions

52. **The length and breadth of a rectangle are increased by 25% and 32%, respectively. The percentage increase in the area of the resulting rectangle will be:**

**A** 65%

**B** 60%

**C** 62%

**D** 64%

**Answer:** A

53. **The ratio of the numbers of boys and girls in a school is 5 : 7. Which of the following could be the total number of students in the school?**

**A** 1440

**B** 1442

**C** 1502

Downloaded from cracku.in

**D** 1441

**Answer:** A

54. **A dealer marked the price of an item at 50% above the cost price. He allowed two successive discounts of 30% and 25% to a particular customer. As a result, he incurred a loss of ₹850. At what price did he sell the item to the said customer?**

**A** ₹3,150

**B** ₹3,250

**C** ₹3,050

**D** ₹3,200

**Answer:** A

55.

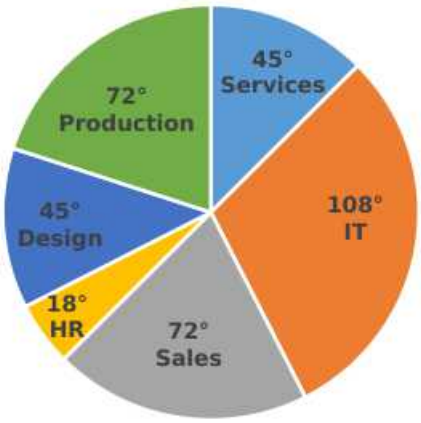

**Study the following pie chart and table and answer the question that follows.**
**The number of people in a company working in various fields**
**Total number of people working = 2800**

**Percentage of females in the company working in various fields:**

| Field | Percentage |
|---|---|
| IT | 45% |
| Sales | 40% |
| HR | 75% |
| Design | 60% |
| Production | 20% |
| Services | 25% |

**The number of females working in HR is what percentage of the total number of people working in all the fields together?**

**A** 3.25%

**B** 3.5 %

**C** 4%

**D** 3.75%

Downloaded from cracku.in

**Answer:** D

56.

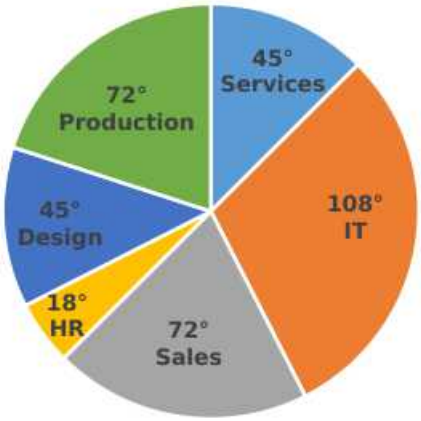

**Study the following pie chart and table and answer the question that follows.**
**The number of people in a company working in various fields**
**Total number of people working = 2800**

**Percentage of females in the company working in various fields:**

| Field | Percentage |
|---|---|
| IT | 45% |
| Sales | 40% |
| HR | 75% |
| Design | 60% |
| Production | 20% |
| Services | 25% |

**The number of females working in the field of Design is:**

**A** 220

**B** 210

**C** 240

**D** 200

**Answer:** B

57. **A man walked at a speed of 6 km/h from point A to B, and came back from point B to A at a speed of 10 km/h. Find the ratio of the time taken by the man in walking from A to B to that from B to A.**

**A** 4 : 3

**B** 5 : 4

**C** 5 : 3

**D** 5 : 2

**Answer:** C

Downloaded from cracku.in

## SSC MTS Previous Papers (DOWNLOAD PDF)

58. **In what time will ₹9,600 become ₹11,094 at $7\frac{1}{2}\%$ p.a. compounded annually?**

**A** 3 years

**B** 2 years

**C** $2\frac{1}{2}$ years

**D** $1\frac{1}{2}$ years

**Answer:** B

59. **A train takes 1 hour and 12 minutes to cover a certain distance at a speed of 90 km/h. If the speed is increased by 40%, then how long will it take to cover $\frac{7}{3}$ of the distance?**

**A** 4 hours

**B** 2 hours

**C** 3 hours

**D** 5 hours

**Answer:** B

60. **A sum of ₹12,500 amounts ₹16,250 in 4 years at simple interest per annum. If the interest rate is increased by 2.5% per annum, then the increased amount for the same period is:**

**A** ₹17,500

**B** ₹17,000

**C** ₹18,000

**D** ₹18,250

**Answer:** A

## SSC CHSL Prevoius Papers (DOWNLOAD PDF)

61. **An article is sold At a profit of $13\frac{1}{4}\%$. Had it been sold for ₹76,70 more, the profit would have been $16\frac{1}{5}\%$. The cost price of the article is:**

**A** ₹3,400

**B** ₹3,600

**C** ₹2,600

**D** ₹2,500

**Answer:** C

62. **The radius of a cylinder is increased by 20% and its height is decreased by 45%. What is the percentage increase/decrease in the volume of the cylinder?**

Downloaded from cracku.in

**A** Increase, 25%

**B** Decrease 20.8%

**C** Decrease, 25%

**D** Increase, 20.8%

**Answer:** B

63. **The value of $5of8 - 6 + [(27 - 3) \div 6 - 4]$ is:**

**A** 19

**B** 34

**C** 54

**D** 26

**Answer:** B

## SSC Stenographer Previous Papers (Download PDF)

64. **5 men and 6 women can earn ₹10,500 in 6 days. 8 men and 12 women can earn ₹24,800 in 8 days. In how many days will 7 men and 10 women earn ₹26,500?**

**A** 15

**B** 10

**C** 12

**D** 14

**Answer:** B

65. **When the numerator of a fraction is increased by 25% and the denominator is increased by $31\frac{1}{4}\%$, it becomes $\frac{5}{14}$. Find the fraction.**

**A** $\frac{3}{8}$

**B** $\frac{3}{11}$

**C** $\frac{7}{8}$

**D** $\frac{5}{8}$

**Answer:** A

66. **The mean of 70 items was 32. Later, it was discovered that two items were misread as 64 and 28 instead of 46 and 81. The correct mean is:**

**A** 32.5

**B** 34

Downloaded from cracku.in

C 33

D 31

**Answer:** A

## SSC GD Constable Previous Papers

67. **The sum of the radius of the base and slant height of a right circular cone is 49 cm. If the total surface area is 1848 $cm^2$, then its height is:**
**(Take $\pi = \frac{22}{7}$ )**

A 36 cm

B 30 cm

C 32 cm

D 35 cm

**Answer:** D

68. **₹86,581 is divided among A and B in the ratio of 9 : 2. The difference between 4 times the share of A and 10 times the share of B is:**

A ₹1,25,936

B ₹1,35,936

C ₹1,36,952

D ₹1,25,963

**Answer:** A

69. **A and B can do a work in 21 days and 14 days, respectively. They started the work by working together, but after 5 days, due to some reasons, B left the work and A completed the remaining work. The whole work was completed in:**

A 13 days

B $13\frac{1}{2}$ days

C $10\frac{1}{2}$ days

D $12\frac{1}{2}$ days

**Answer:** B

## SSC CGL Previous Papers (DOWNLOAD PDF)

70. **The present ages of a mother and her son are in the ratio of 6 : 1. When the son becomes as old as his mother now, then the ratio of his father's age to his mother's age is 13 : 11. When the son becomes as old as his father now, then the sum of the ages of the father and son will be 115 years. The present age of the father is:**

A 40 years

B 45 years

Downloaded from cracku.in

**C** 42 years

**D** 44 years

**Answer:** A

71. **The average age of two persons 5 years ago was 7.5 years. Find their average age after 5 years.**

**A** 18 years

**B** 17.5 years

**C** 18.5 years

**D** 17 years

**Answer:** B

72. **The selling price of 28 articles is the same as the cost price of 18 articles. Find the profit or loss percentage.**

**A** Profit $35\frac{5}{7}\%$

**B** Loss $32\frac{5}{7}\%$

**C** Loss $35\frac{5}{7}\%$

**D** Profit $32\frac{5}{7}\%$

**Answer:** C

## SSC CGL Free Mock Test (Latest Pattern)

Downloaded from cracku.in

73.

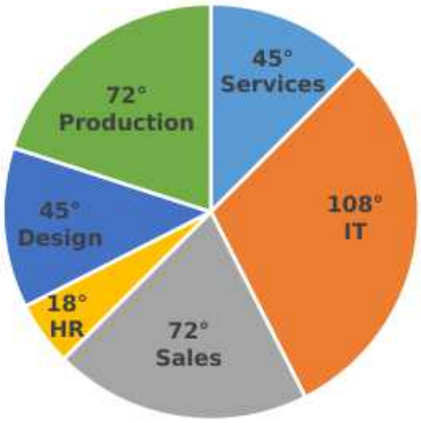

**Study the following pie chart and table and answer the question given that follows. image**
**The number of people in a company working in various fields**
**Total number of people working= 2800**

**Percentage of females in the company working in various fields:**

| Field | Percentage |
|---|---|
| IT | 45% |
| Sales | 40% |
| HR | 75% |
| Design | 60% |
| Production | 20% |
| Services | 25% |

**The total number of males working in the fields of Sales and IT is:**

**A** 698

**B** 798

**C** 788

**D** 789

**Answer:** B

74. **Let $x$ and y be two positive numbers such that $x$ > y. The average of 50% of $x$ and 30% of y is 34.5. If the difference between $x$ and y is 10, then the average of $x$ and y is:**

**A** 85

**B** 80

**C** 75

**D** 64

**Answer:** A

75. **The perimeter and area of a rectangular sheet are 94 m and 420 $m^2$ respectively. The length of the diagonal will be:**

Downloaded from cracku.in

**A** 32 m

**B** 36 m

**C** 35 m

**D** 37 m

**Answer:** D

## SSC CHSL Free Mock Test (Latest Pattern)

### General Awareness

76. **Which one of the following is a ritual folk art traditional to the state of Kerala?**

**A** Margomkali

**B** Manjari

**C** Phad

**D** Pithora

**Answer:** A

## SSC Stenographer Previous Papers (Latest Pattern)

77. **Energy and carbon requirements of the autotrophic organism are fulfilled by _____.**

**A** lysis

**B** photosynthesis

**C** prognosis

**D** glycolysis

**Answer:** B

78. **Which river creates the Jog Falls, also called Gersoppa Falls?**

**A** Kabini river

**B** Kali river

**C** Shimsha river

**D** Sharavati river

**Answer:** D

79. **In 1818, the Holkar Dynasty signed the Treaty of Mandsaur with the _____.**

**A** Danish

**B** Dutch

Downloaded from cracku.in

**C** British

**D** French

**Answer:** C

## SSC GD Constable Free Mock Test (Latest Pattern)

80. **Which layer of atmosphere can experience burning up of meteorites?**

**A** Mesosphere

**B** Exosphere

**C** Thermosphere

**D** Stratosphere

**Answer:** A

81. **Which Indian city has the Nilachal Hills?**

**A** Bareilly

**B** Guwahati

**C** Indore

**D** Gangtok

**Answer:** B

82. **Which Article of the Constitution of India defines the power of the President to grant pardons, etc, and to suspend, remit or commute sentences in certain cases?**

**A** Article 72

**B** Article 81

**C** Article 55

**D** Article 63

**Answer:** A

## SSC MTS Free Mock Test (Latest Pattern)

83. **With which of the following sports is Fouaad Mirza associated?**

**A** Swimming

**B** Rugby

**C** Judo

**D** Equestrian

**Answer:** D

Downloaded from cracku.in

84. **What is the amount of unit assistance provided under Pradhan Mantri Awas YojanaGramin in hilly states?**

**A** ₹1.15 lakh

**B** ₹1.50 lakh

**C** ₹1.25 lakh

**D** ₹1.30 lakh

**Answer:** D

85. **What is the total number of female Members of Parliament in the 17th Lok Sabha?**

**A** 56

**B** 64

**C** 78

**D** 81

**Answer:** C

## SSC CPO Free Mock Test (Latest Pattern)

86. **Who among the following Indian shooter won a gold in the 10 m air rifle category in 2018 ISSF Junior World Cup?**

**A** Aparajita Singh

**B** Elavenil Valarivan

**C** Rahi Sarnobat

**D** Anisa Sayyed

**Answer:** B

87. **Complex food substances break down into simpler ones with the help of:**

**A** hormones

**B** enzymes

**C** fungi

**D** bacteria

**Answer:** B

88. **The _____ movement was led by Chaudhary Devi Lal in 1987.**

**A** Sangharsh Yudh

**B** Insaaf Yudh

**C** Maha Yudh

**D** Nyaya Yudh

Downloaded from cracku.in

**Answer:** D

SSC MTS Free Preparation App

89. **Bhavartha Dipika and Amritanubhava are the sacred books of the people of _____.**

**A** Haryana

**B** Gujarat

**C** Maharashtra

**D** Rajasthan

**Answer:** C

90. **What is the network of air tubes for gas exchange in insects?**

**A** Gills

**B** Diaphragm

**C** Tracheae

**D** Spiracles

**Answer:** C

91. **Which ministry among the following got the highest budgetary allocation in Indian Union Budget 2020?**

**A** Ministry of Women and Child Development

**B** Defence

**C** Micro Small and Medium Enterprises

**D** Education

**Answer:** B

285 SSC Mocks - Just RS. 249

92. **Who among the following founded the 'Servants of India Society'?**

**A** Gopal Krishna Gokhale

**B** Sarojini Naidu

**C** Gopinath Bordoloi

**D** Ramabai Ranade

**Answer:** A

93. **Who is the author of the book 'Why I am an Atheist'?**

**A** Jyotiba Phule

Downloaded from cracku.in

**B** Raja Ram Mohan Roy

**C** Bhagat Singh

**D** BR Ambedkar

**Answer:** C

94. **_____ contains an enzyme called lingual lipase, which breaks down fats.**

**A** The small intestine

**B** The large intestine

**C** Saliva

**D** The stomach

**Answer:** C

SSC Exam Free Videos (Youtube)

95. **Which among the following comes under the theme of 'Aspirational India' according to Budget 2020?**

**A** Education and skills

**B** Culture and tourism

**C** Infrastructure

**D** New economy

**Answer:** A

96. **Which goats' underfur is woven into fine shawls called Pashmina shawls?**

**A** Kashmiri goat

**B** Jamnapari goat

**C** Alpine goat

**D** Boer goat

**Answer:** A

97. **'Kamsale' is a dance form traditional to the state of _____.**

**A** Karnataka

**B** Gujarat

**C** Goa

**D** Assam

**Answer:** A

SSC Study Material

Downloaded from cracku.in

98. **Chakradhar Samaroh is organised by the Ustad Allaudin Khan Sangeet Academy andthe Chakradhar Lalit Kala Kendra to commemorate the glorious memory of Maharaja Chakradhar Singh who founded the _____ Gharana in music.**

**A** Allahabad

**B** Lucknow

**C** Gwalior

**D** Raigarh

**Answer:** D

99. **'Rikhampada' is a traditional dance of _____.**

**A** Arunachal Pradesh

**B** Uttar Pradesh

**C** Himachal Pradesh

**D** Madhya Pradesh

**Answer:** A

100. **The Portuguese explorer Vasco da Gama landed in _____ in the year 1498.**

**A** Tuticorin

**B** Calicut

**C** Nagarcoil

**D** Calangute

**Answer:** B

SSC Daily Practice Set

SSC MTS Previous Papers (DOWNLOAD PDF)

SSC CHSL Prevoius Papers (DOWNLOAD PDF)

SSC Stenographer Previous Papers (Download PDF)

SSC GD Constable Previous Papers

SSC CGL Previous Papers (DOWNLOAD PDF)

SSC CGL Free Mock Test (Latest Pattern)

Downloaded from cracku.in

SSC CHSL Free Mock Test (Latest Pattern)

SSC Stenographer Previous Papers (Latest Pattern)

SSC GD Constable Free Mock Test (Latest Pattern)

SSC MTS Free Mock Test (Latest Pattern)

SSC CPO Free Mock Test (Latest Pattern)

SSC MTS Free Preparation App

285 SSC Mocks - Just RS. 249

SSC Exam Free Videos (Youtube)

SSC Study Material

SSC Daily Practice Set

SSC GK Free Tests

SSC GK Questions

Downloaded from cracku.in